Worksheet 4, Chem 51C, Jarvo

1. a.

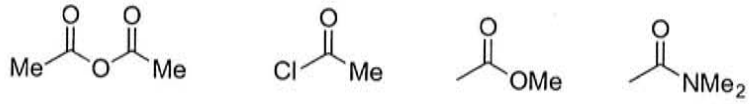

Rank the electrophilicity of the following compounds from most to least:

A B C D

B > A > C > D

b.

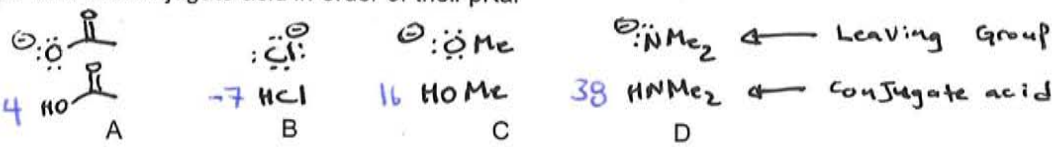

For each compound above, draw the leaving group when reacting with Nuc: and rank the conjugate acid in order of their pKa:

pKa 4 HO A -7 HCl B 16 HOMe C 38 HNMe2 D

← Leaving Group

← Conjugate acid

highest pka D > C > A > B lowest pka

c.

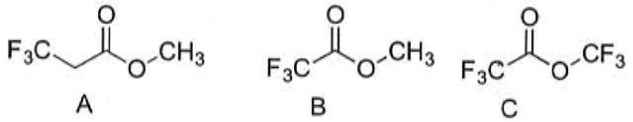

Rank the following from most to least electrophilic:

A B C

C > B > A

d. Fill in the correct nucleophile and electrophile from the table to complete the retrosyntheses.

Nucleophiles	Electrophiles
A 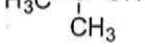	E 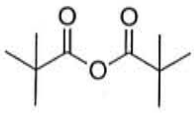
B	F 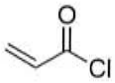
C 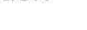	G 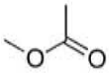
D 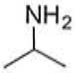	H 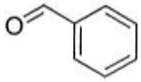
	I 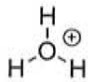

Products

i. 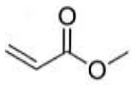 ⟹ F + B

ii. 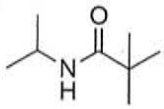 ⟹ E + D

iii. 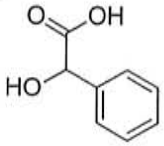 ⟹ H + C

then I

2. Fill in the boxes with the appropriate starting material, reagent or major product.
Show stereochemistry where appropriate

a.

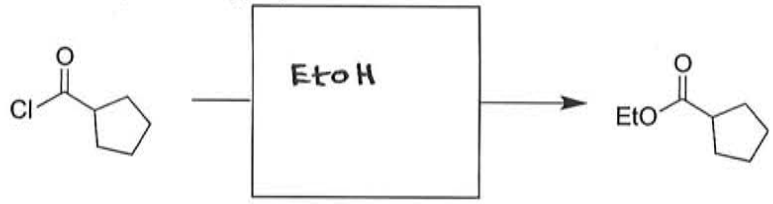

b.

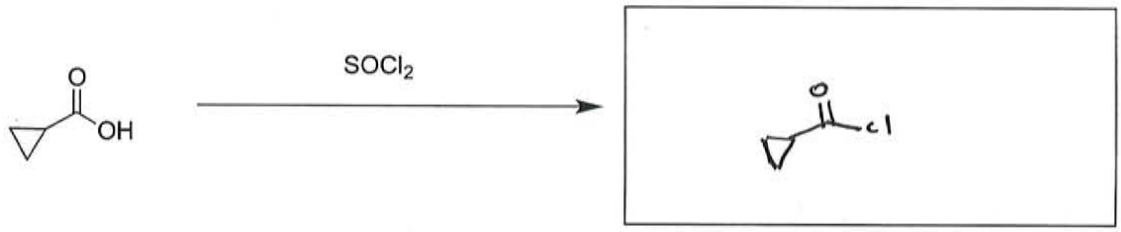

c.

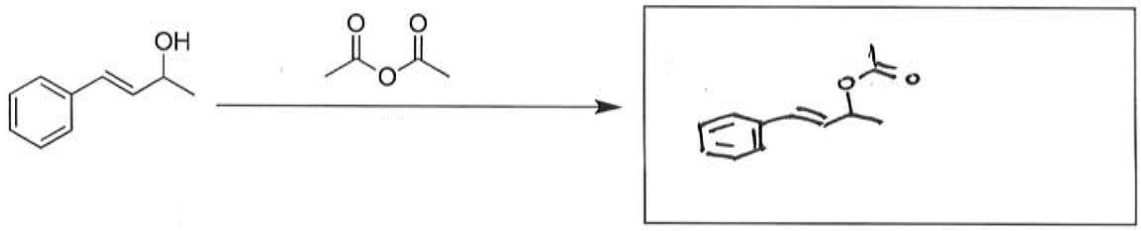

d.

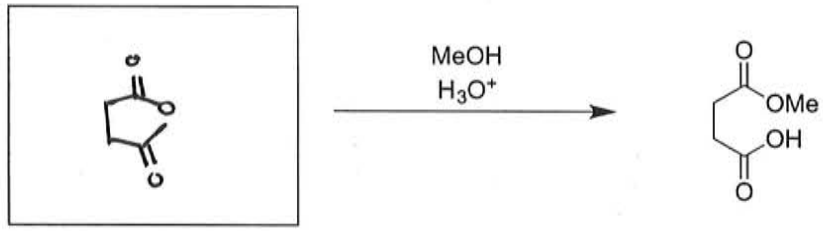

e.

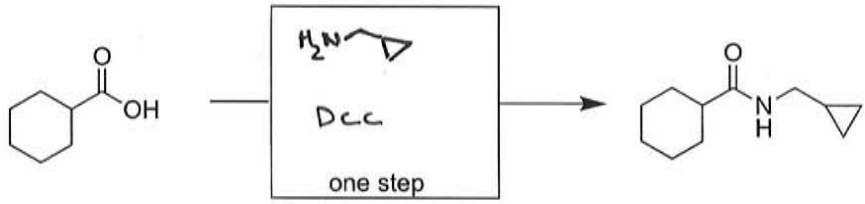

f.

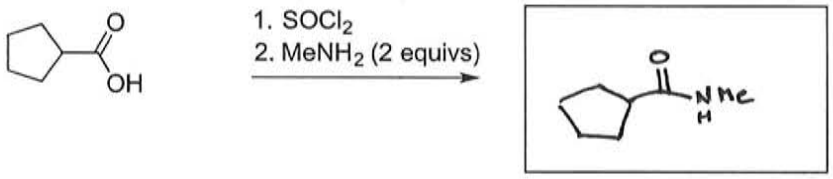

g.

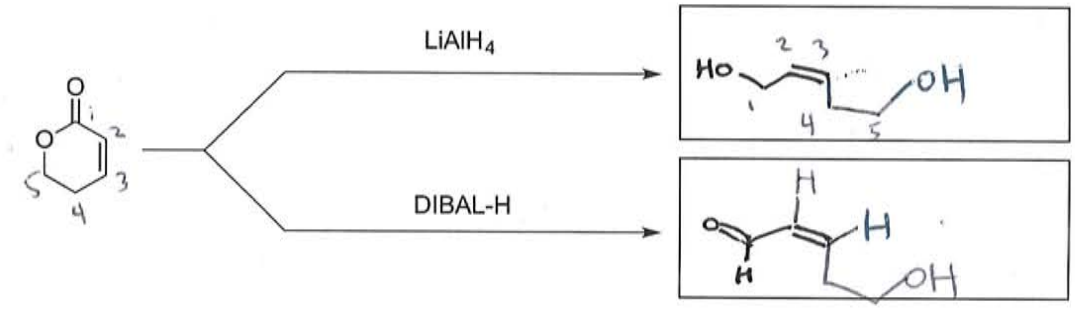

3. Fill in the blank and provide an arrow-pushing mechanism.

a.

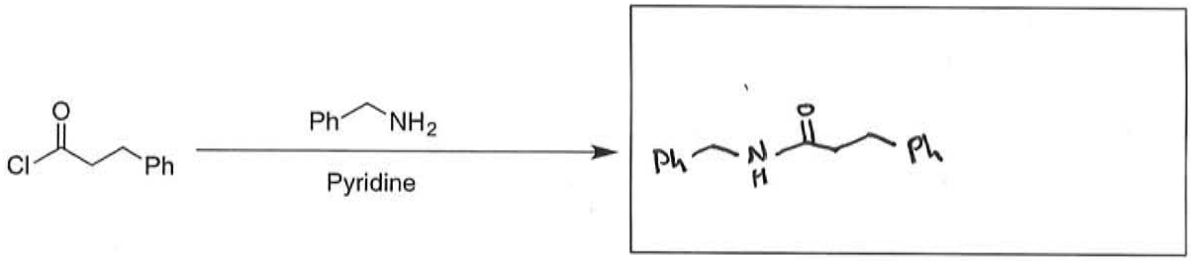

b.

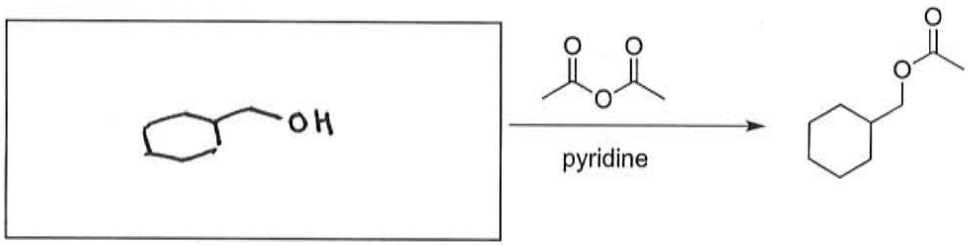

c.

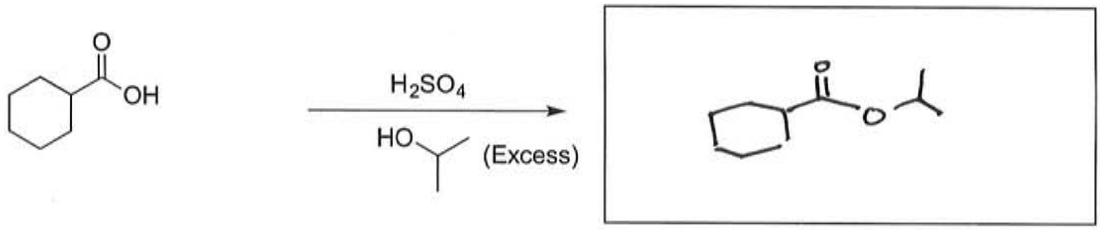

d.

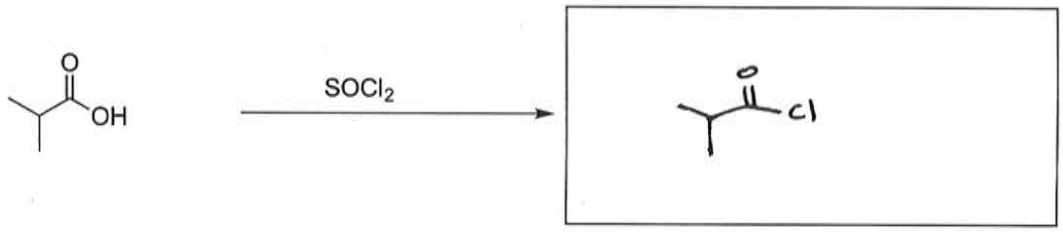

3. a)

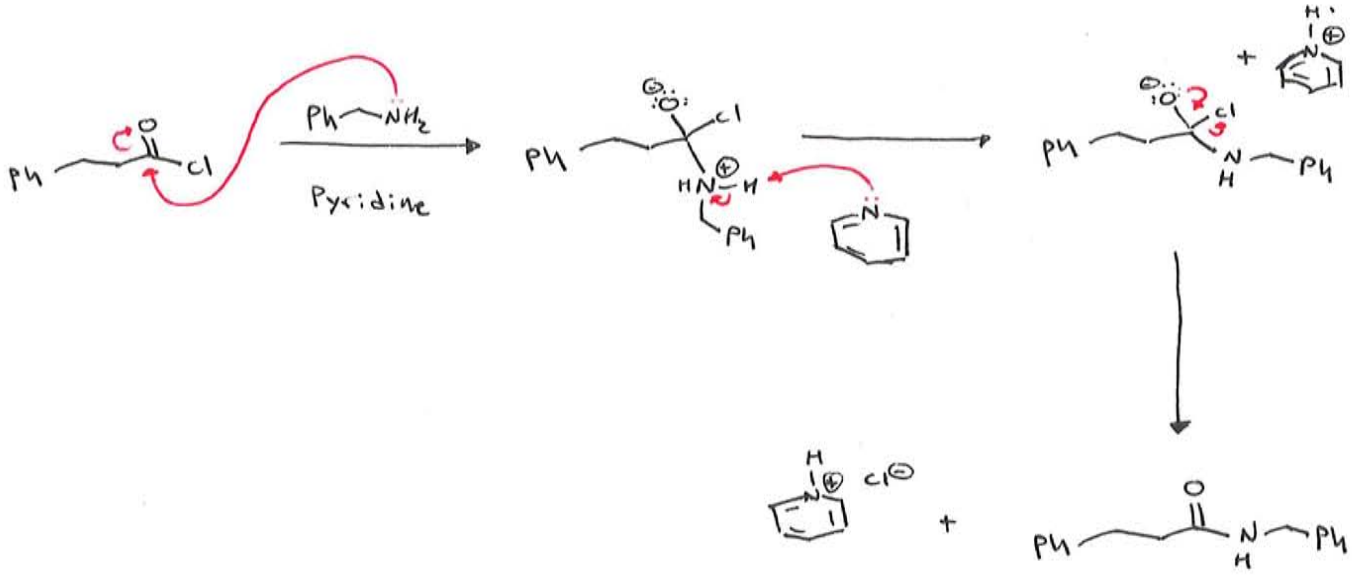

3. b)

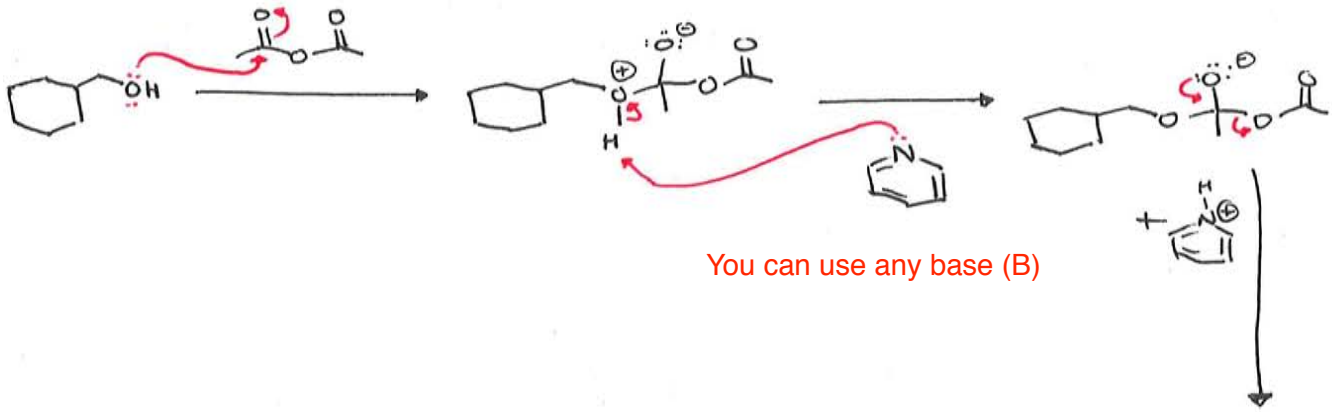

You can use any base (B)

3. c)

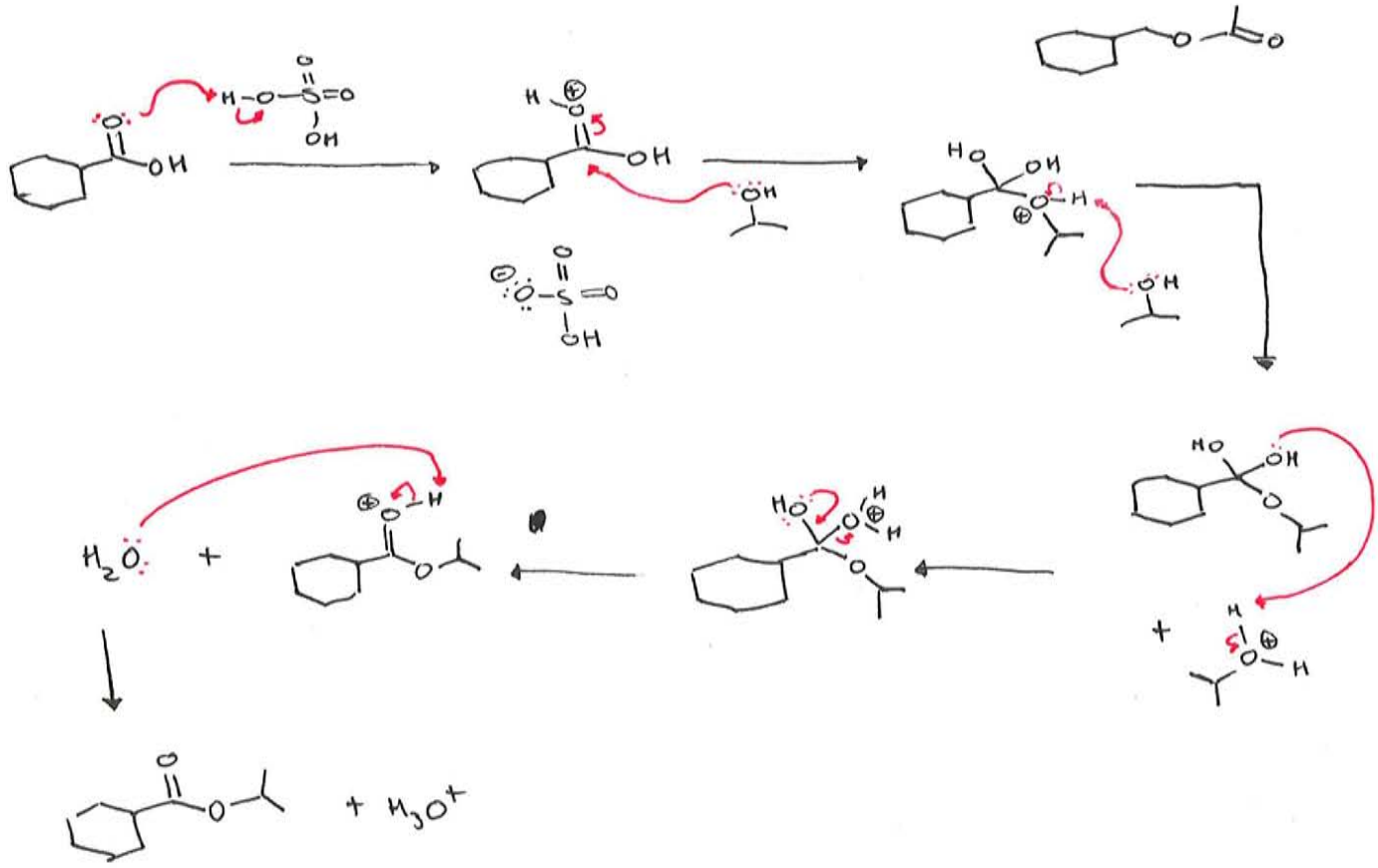

3. d)

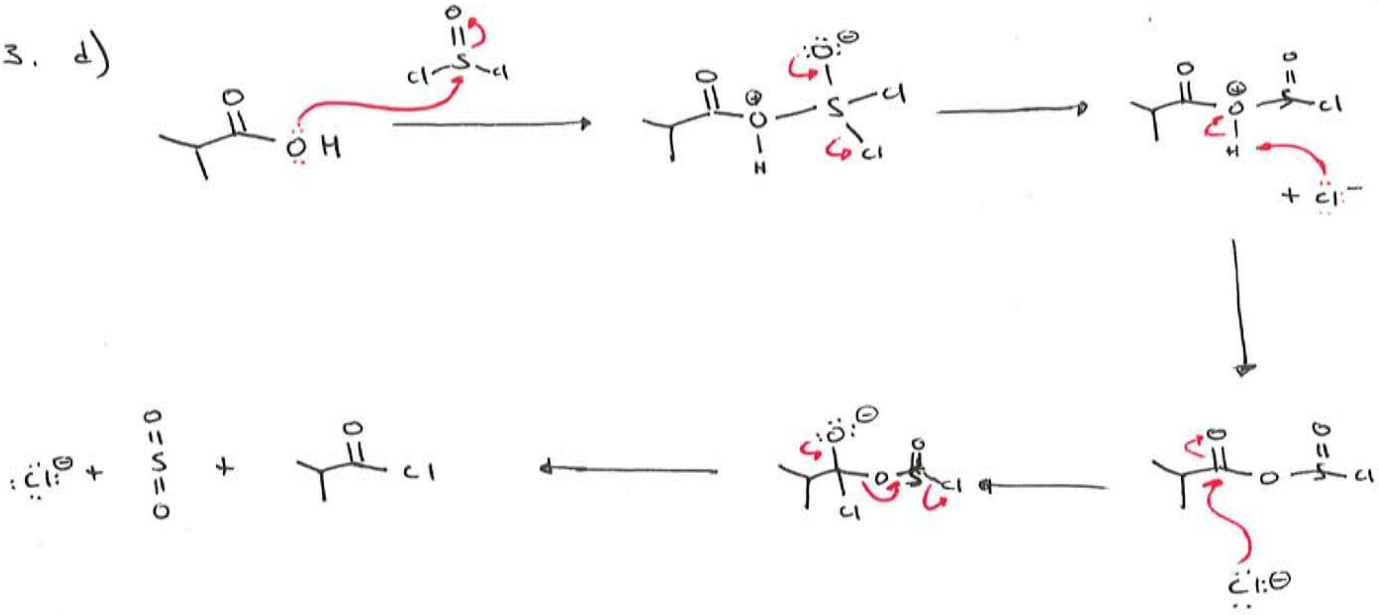

4.

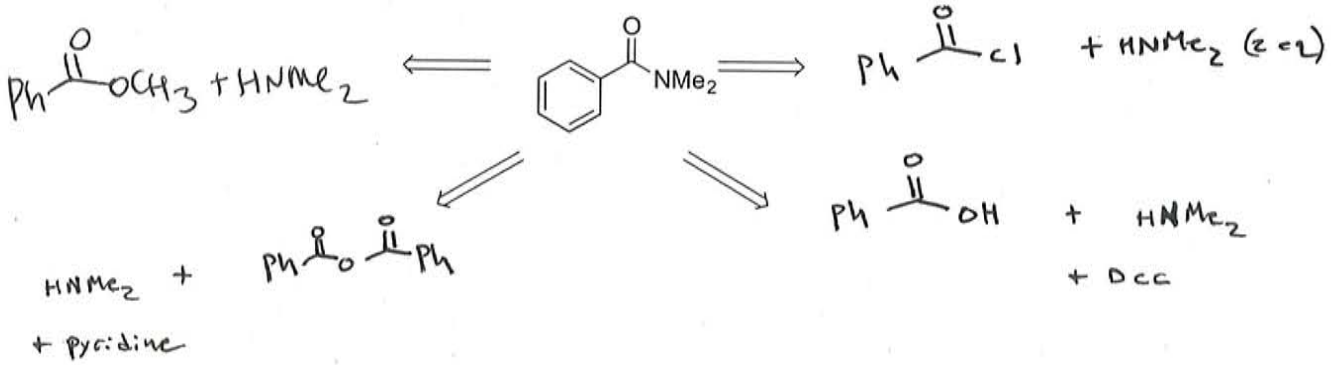

Show at least four different methods for synthesis of the amide below, each one from a different starting material and using different reagents.

5. Propose syntheses of the targets shown below. You can use any of the possible starting materials and any reagent you wish. All the carbon must come from the starting materials provided.

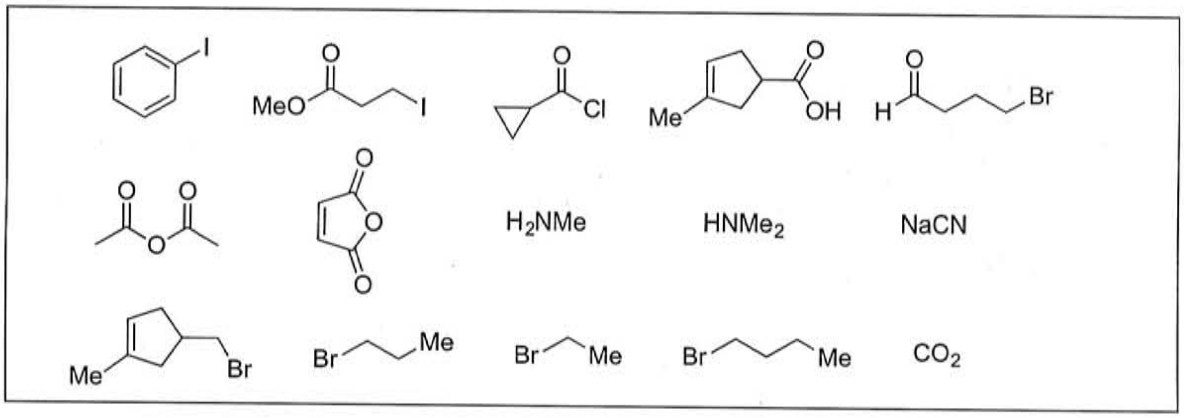

Target A.

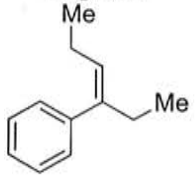

Target B.

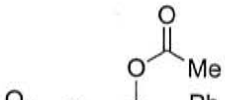

Target C.

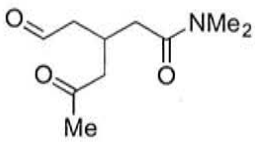

Target D.

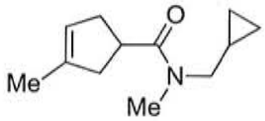

Target E.

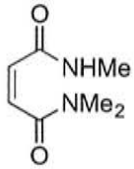

5. a)

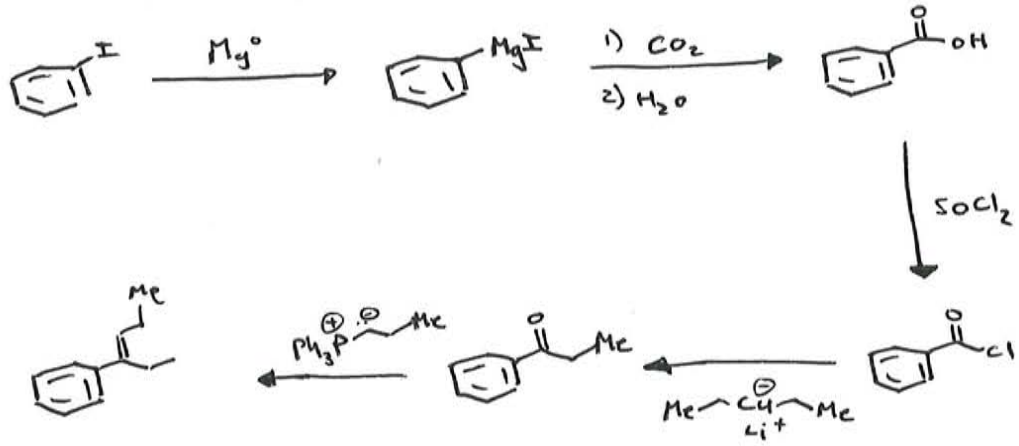

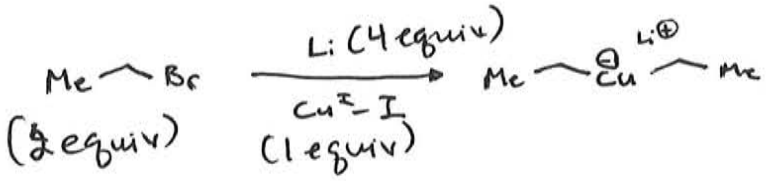

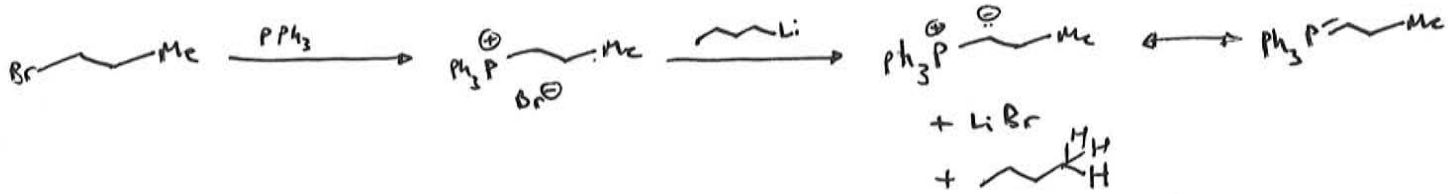

5. b)

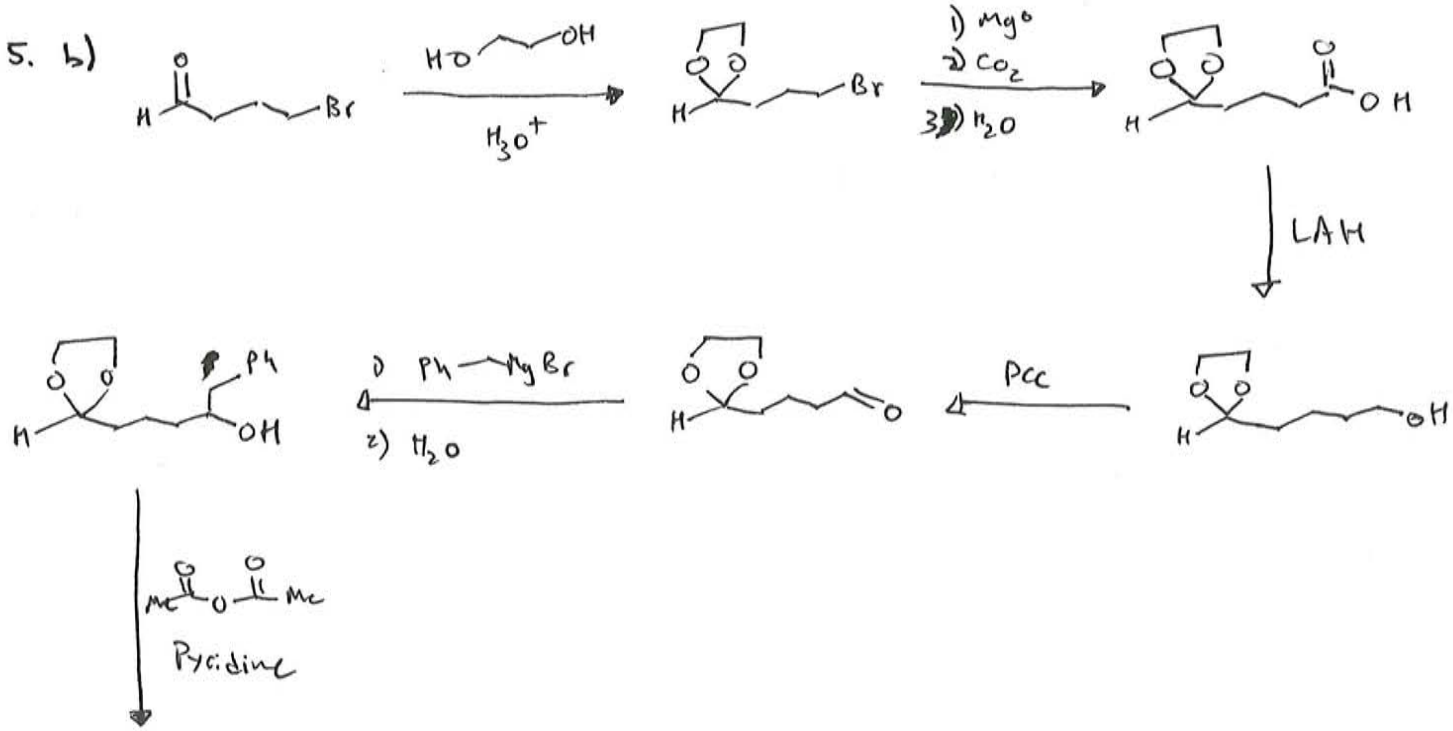

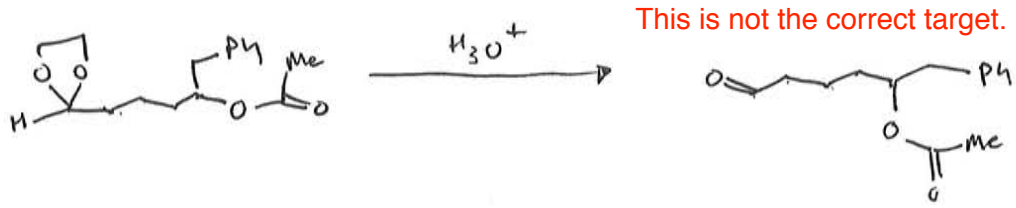

This is not the correct target. See next page

Target B: 5b)

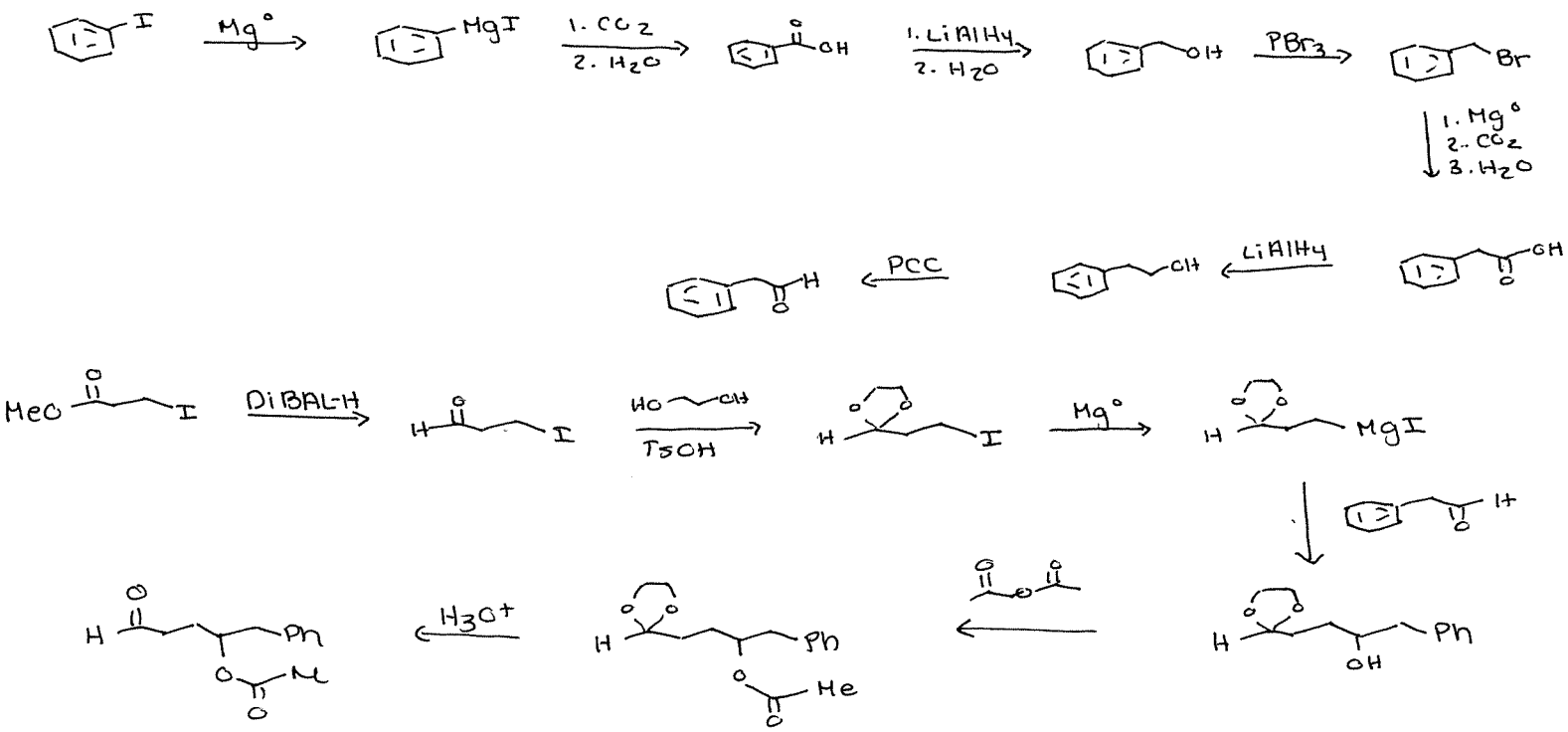
Mg°
1. CO2
2. H2O
1. LiAlH4
2. H2O
PBr3
1. Mg°
2. CO2
3. H2O
LiAlH4
PCC
MeO
DiBAL-H
HO OH
TsOH
Mg°
MgI
Ph
OH
H3O+
Me

5. c)

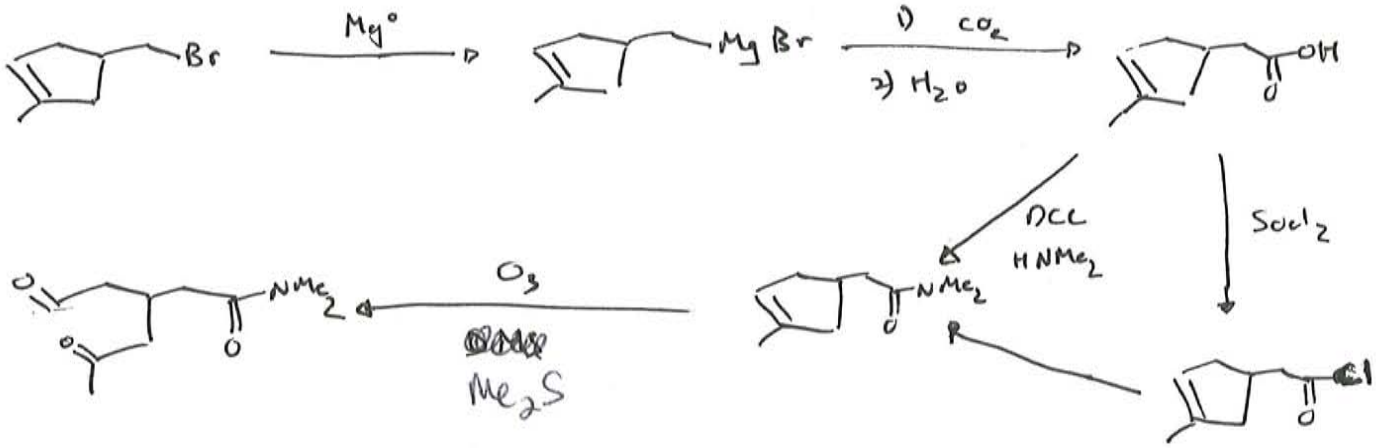

Alternative

5. c)

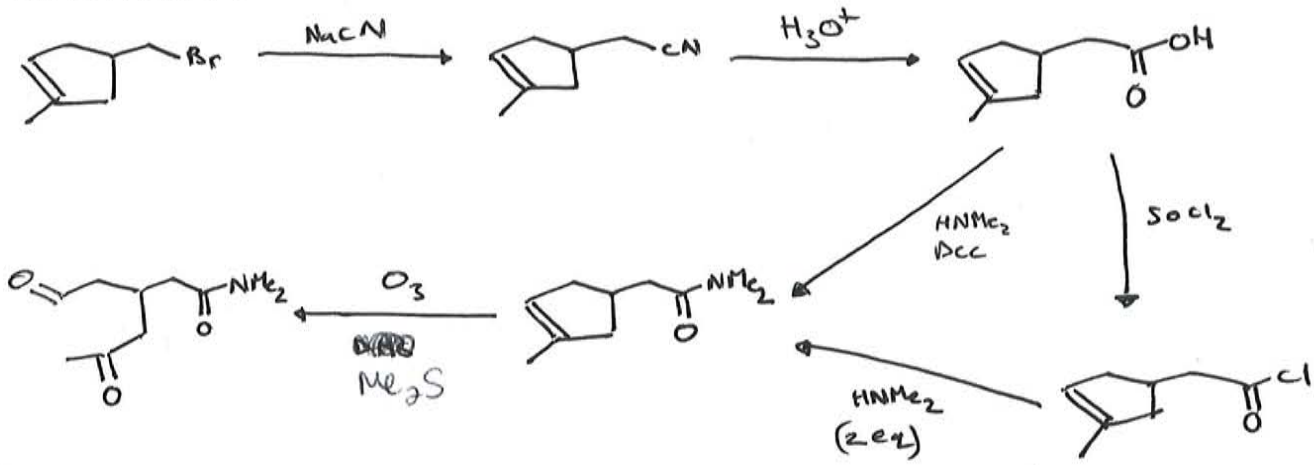

5. d)

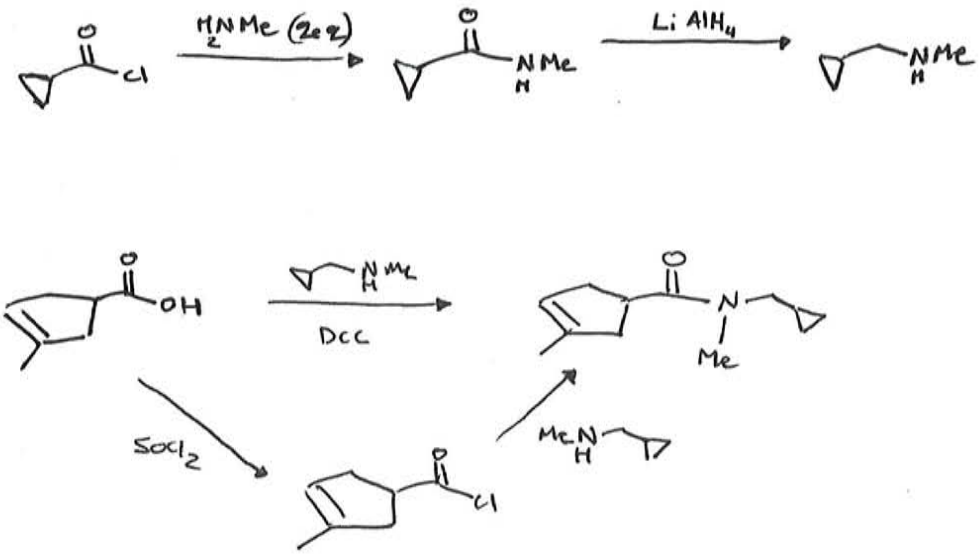

5. e)

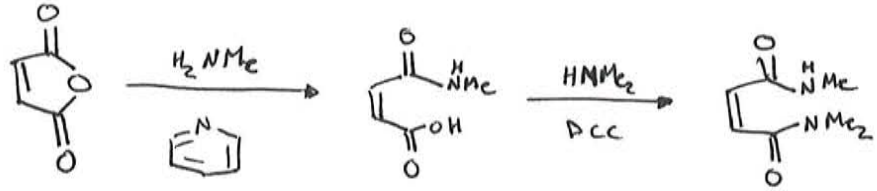

6.

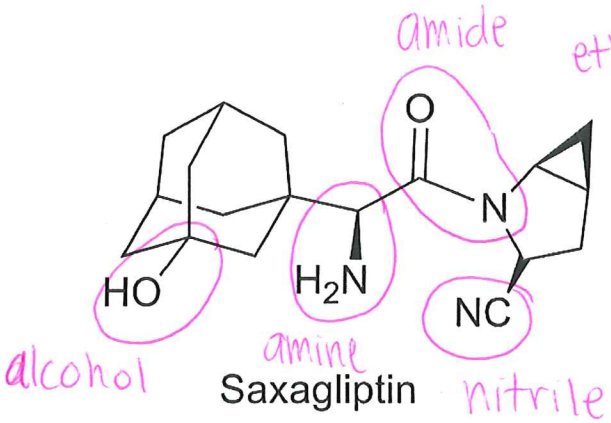

In each of the following natural products or medicines, circle and label the functional groups: acetal, alcohol, amide, amine, epoxide, ester, ether, hemiacetal, ketone, nitrile

Saxagliptin
(Onglyza®)

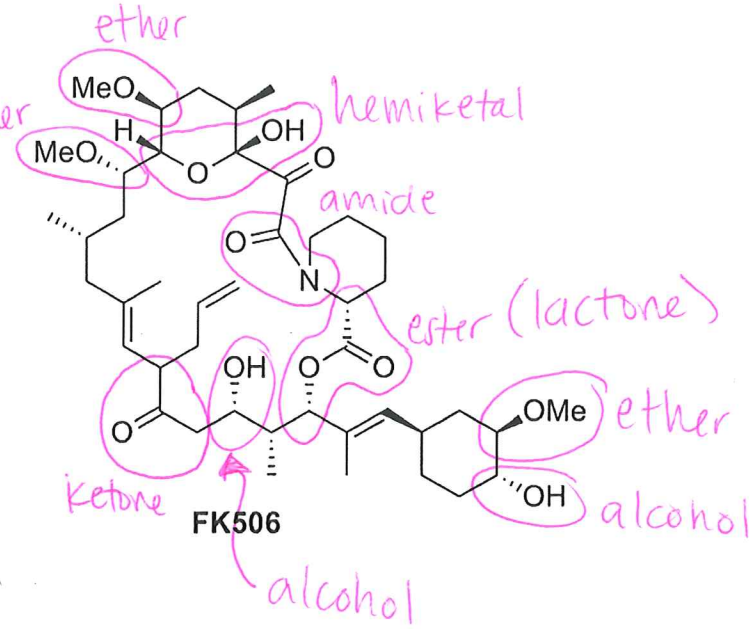

FK506

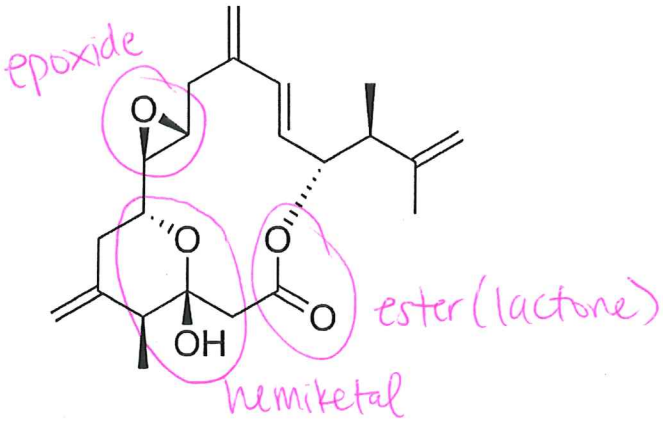

(–)-Amphidinolide P