Organic Chemistry Peer Tutoring Department
University of California, Irvine
Rijul Malik (rijulm@uci.edu)

Chem 51C
Professor Van Vranken
https://sites.uci.edu/ochemtutors/

Week 4 Worksheet

1.

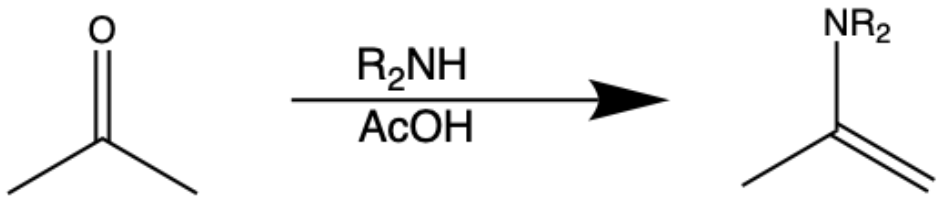

Draw the mechanism for the following mechanism

2. Provide the product for each reaction

A.

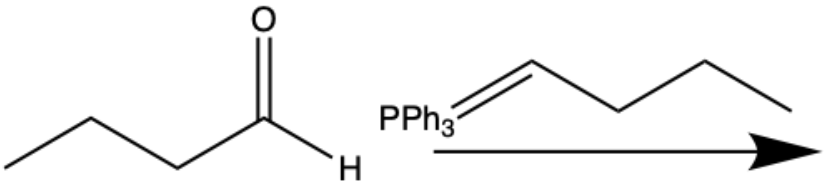

B.

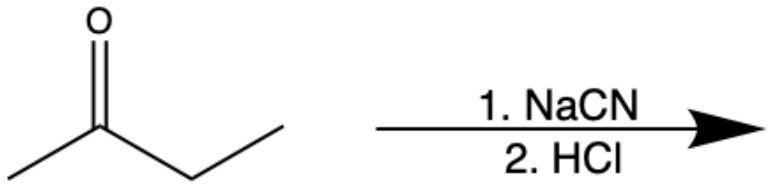

3.

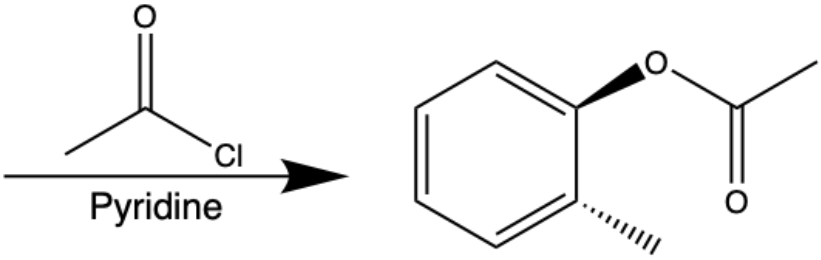

Provide the starting material for the following reaction

4.

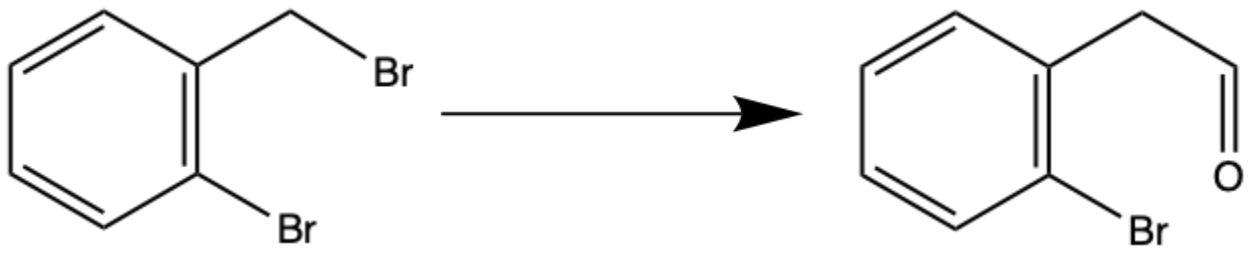

Provide the reagents necessary to go from the starting material to the final product. Draw the intermediate(s).

Br
Br
O
Br